



ICE-BASED



Distributed Practice




Elaborati ve Hidre Trakin



1. 2.

3.

Self Assessment



Exercise

Not taking water into account, find the value of α during a regular sand failure. Assume a study of the soil is $\sigma_1 = 100$ kPa and $\sigma_3 = 30$ kPa.



